Leprechaun Coordinate Mapping

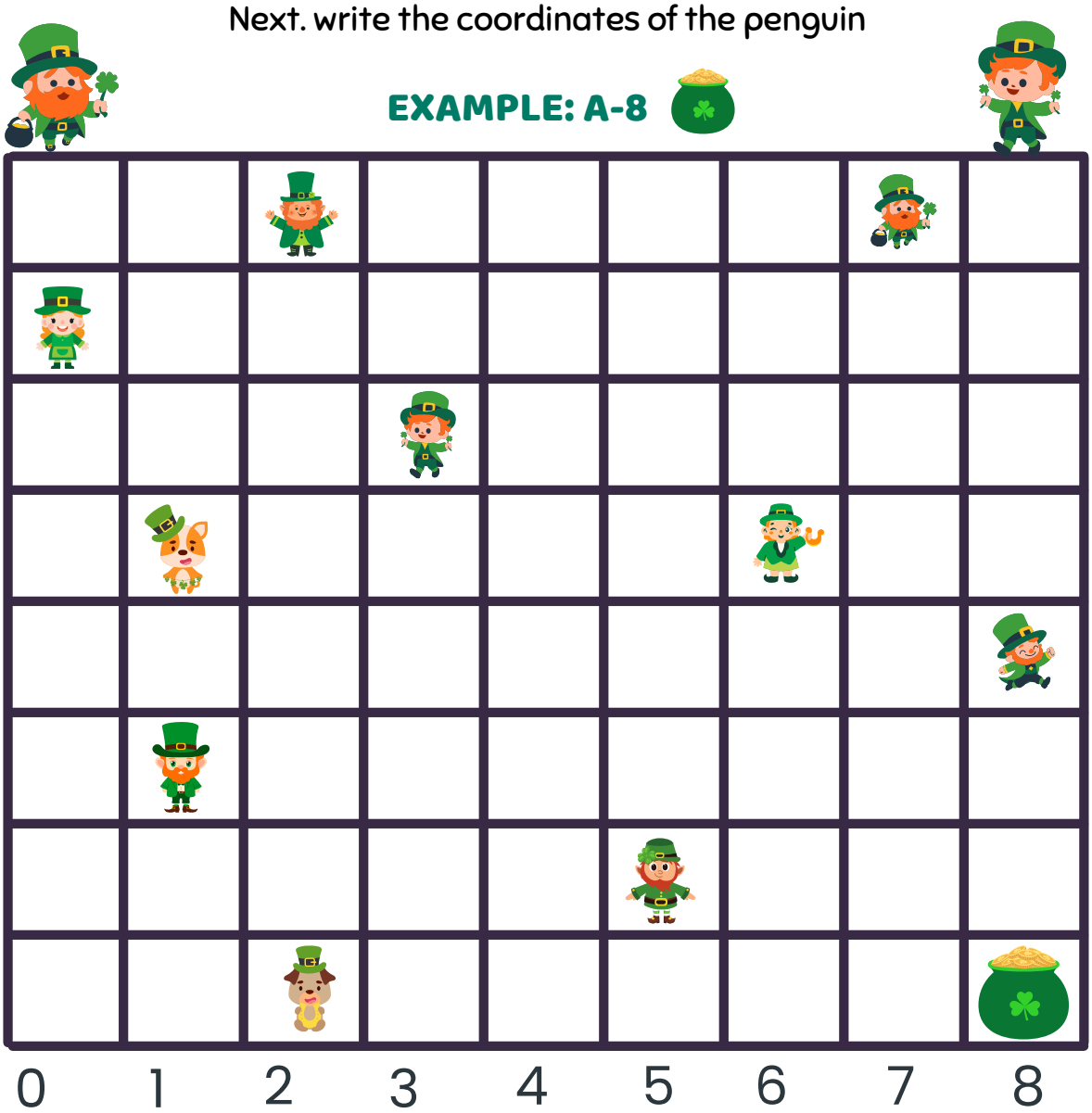

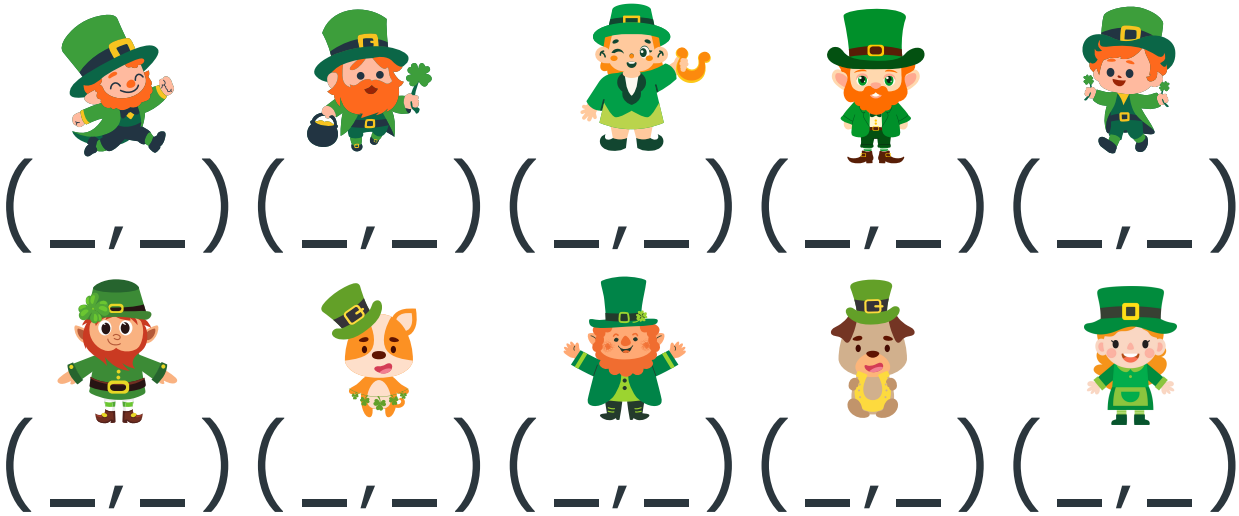

TASK: Locate each cupid in the below grid.
Next. write the coordinates of the penguin

EXAMPLE: A-8