Cupid Coordinate Mapping

TASK: Locate each cupid in the below grid.
Next. write the coordinates of the cupid

EXAMPLE: A-8

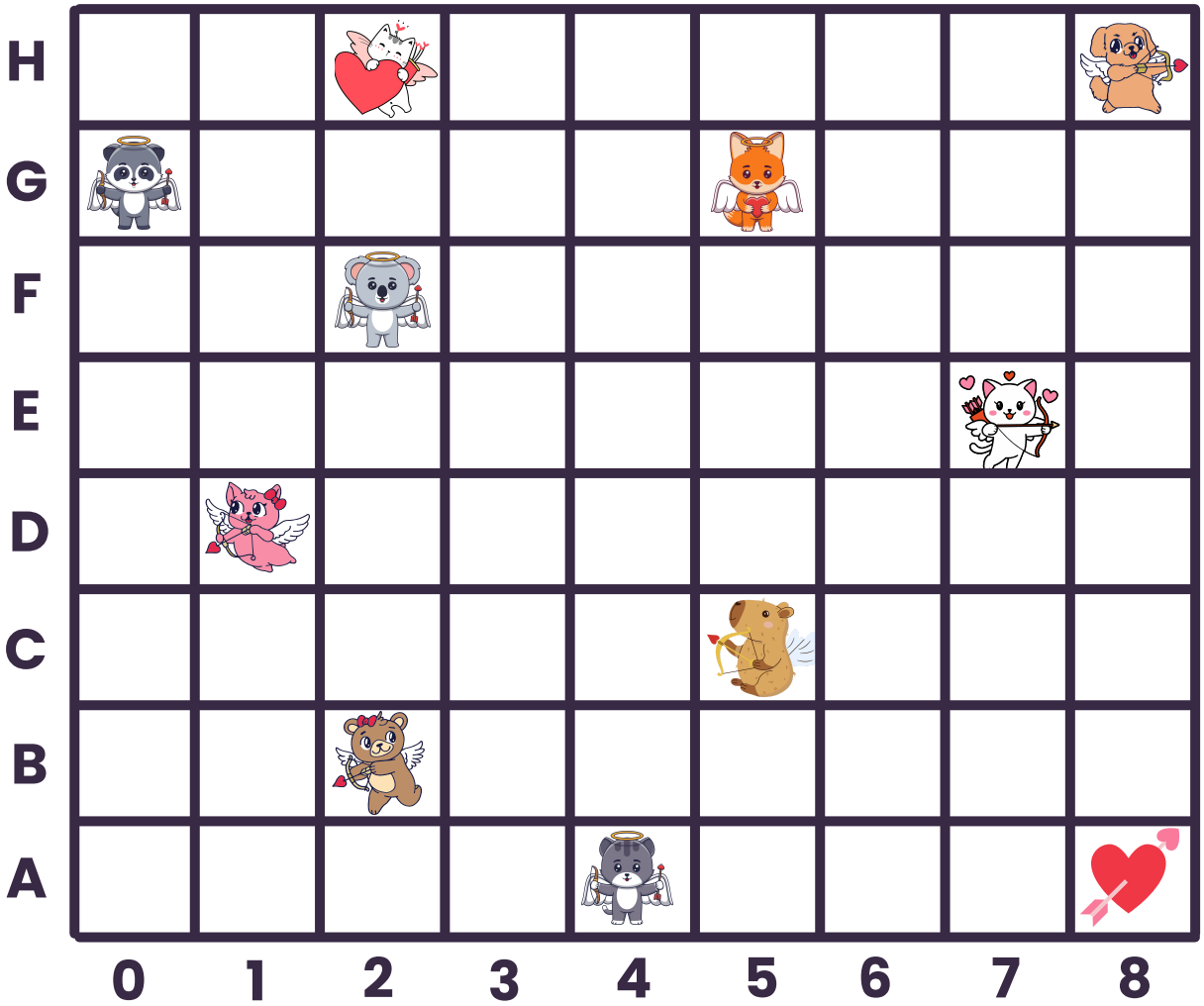

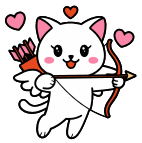
(_ , _)

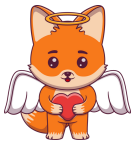
(_ , _)

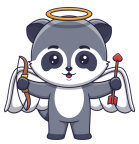
(_ , _)

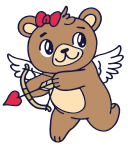
(_ , _)

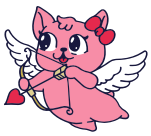
(_ , _)

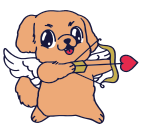
(_ , _)

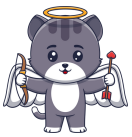
(_ , _)

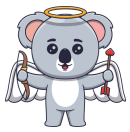
(_ , _)

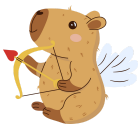
(_ , _)

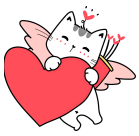
(_ , _)